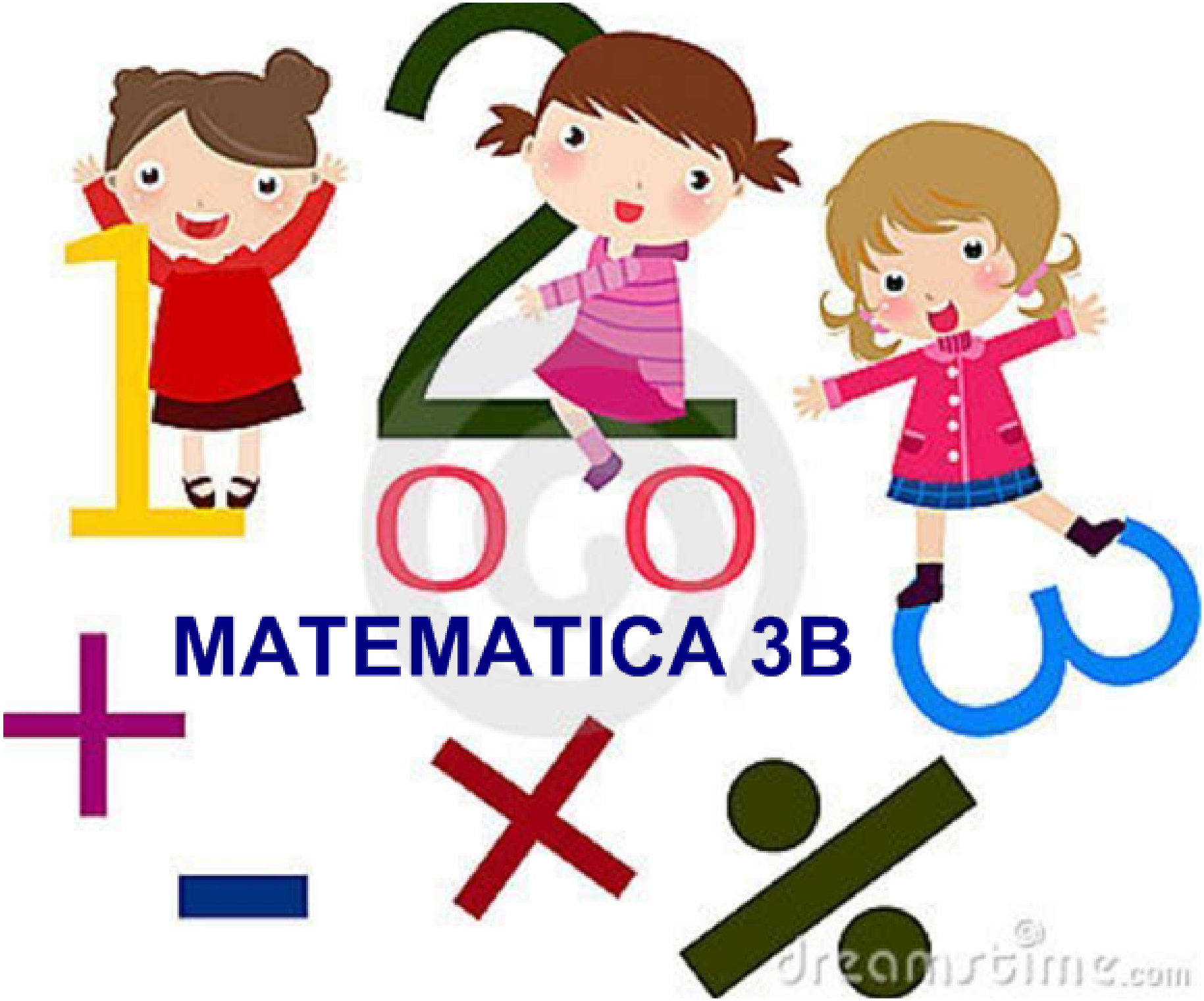
MATEMATICA 3B
dreamstime.com

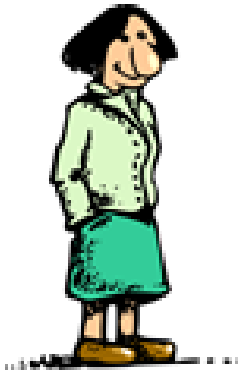

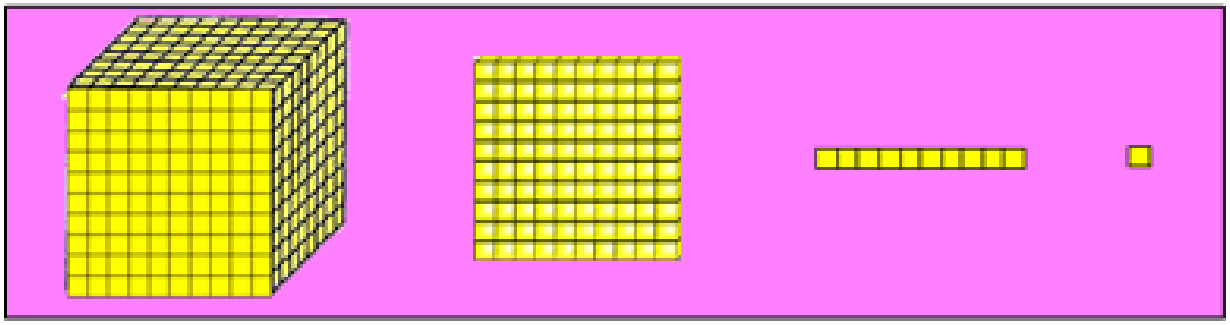

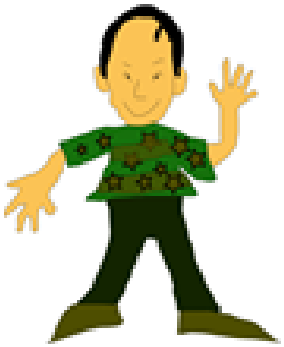

COMPONI IL NUMERO: 130

uK	h	da	u

0
1
2
3
4
5
6
7
8
9

SCOMPONI IL NUMERO: u ☐ da ☐ h ☐ uK ☐

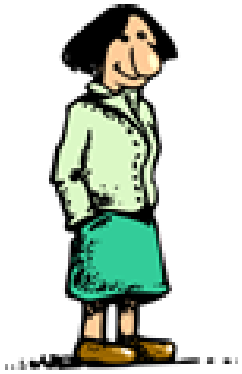

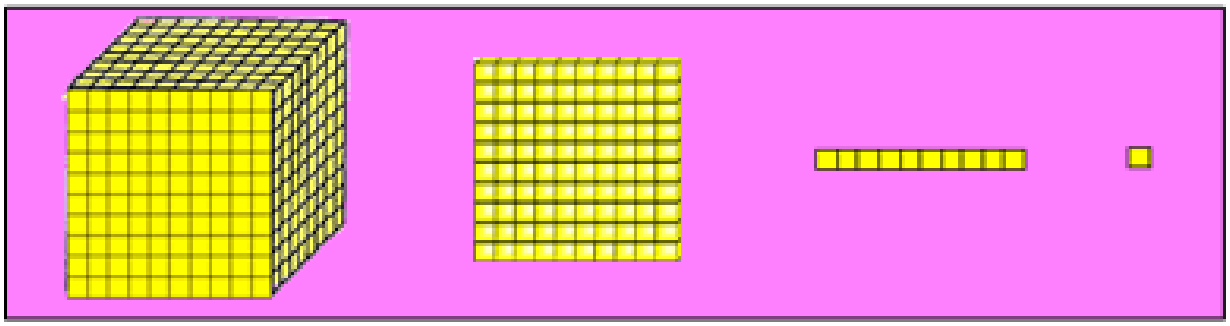

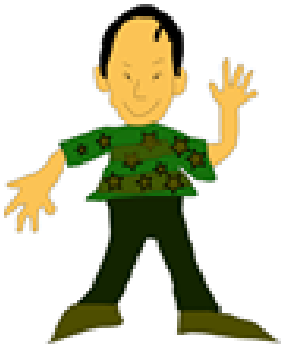

COMPONI IL NUMERO: 115

uK	h	da	u

0
1
2
3
4
5
6
7
8
9

SCOMPONI IL NUMERO: u ☐ da ☐ h ☐ uK ☐

COMPONI IL NUMERO: 200

uK	h	da	u

0
1
2
3
4
5
6
7
8
9

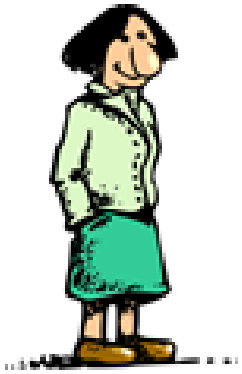

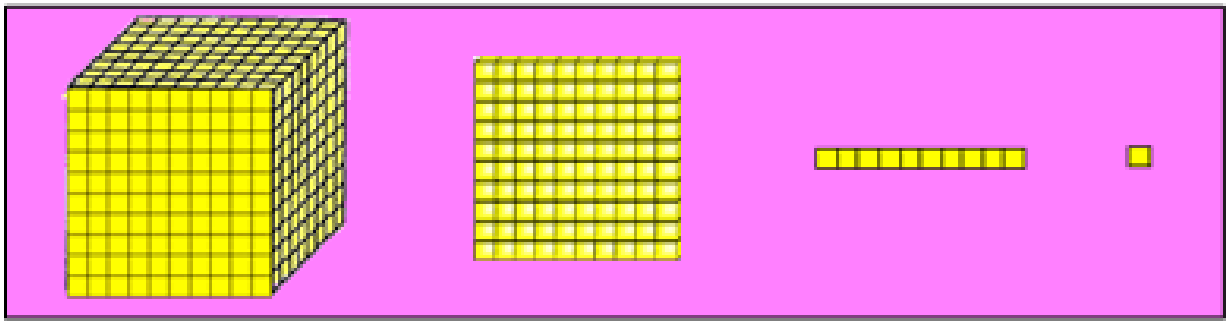

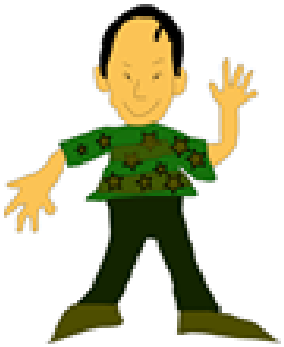

SCOMPONI IL NUMERO: u ☐ da ☐ h ☐ uK ☐

COMPONI IL NUMERO: 250

uK	h	da	u

0
1
2
3
4
5
6
7
8
9

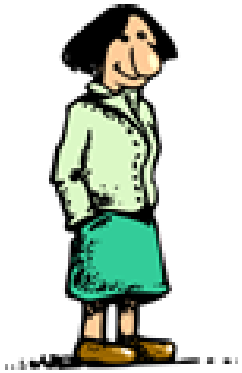

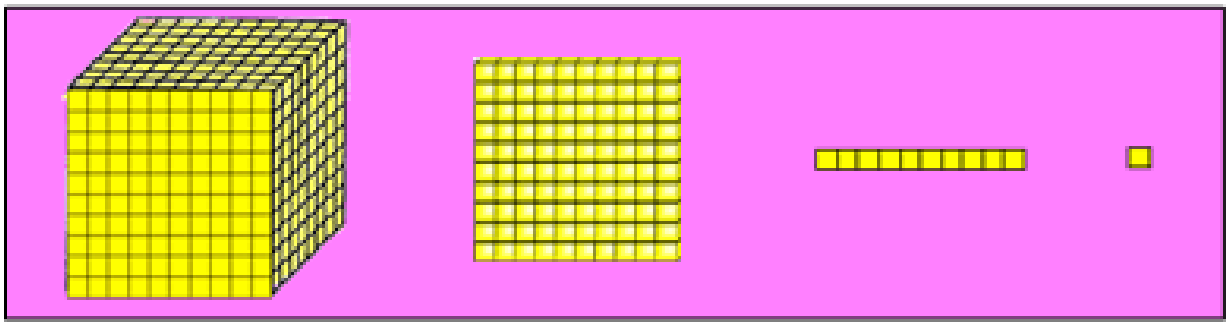

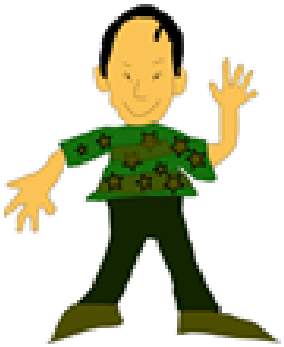

SCOMPONI IL NUMERO: u ☐ da ☐ h ☐ uK ☐

COMPONI IL NUMERO: 205

uK	h	da	u

0
1
2
3
4
5
6
7
8
9

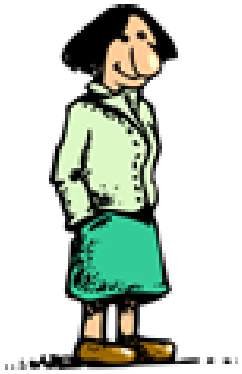

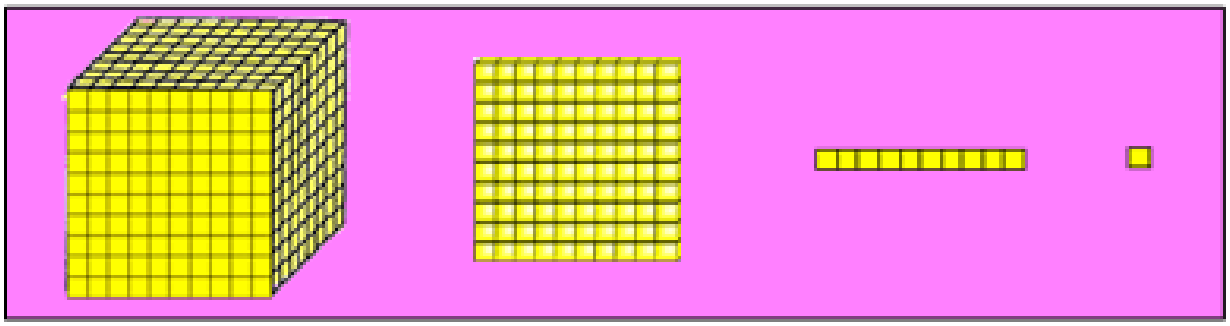

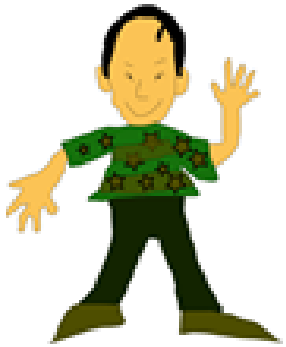

SCOMPONI IL NUMERO: u ☐ da ☐ h ☐ uK ☐

COMPONI IL NUMERO: 303

uK	h	da	u

0
1
2
3
4
5
6
7
8
9

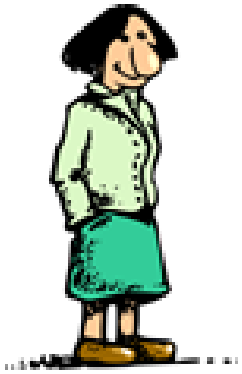

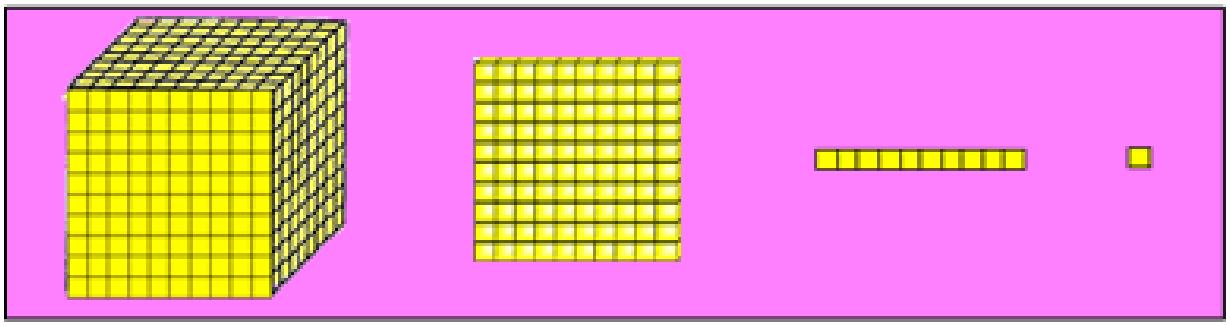

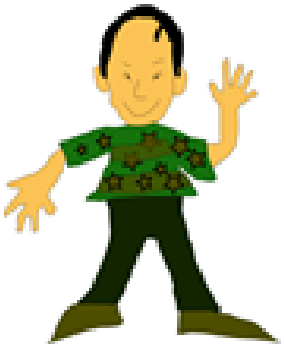

SCOMPONI IL NUMERO: u ☐ da ☐ h ☐ uK ☐

COMPONI IL NUMERO: 333

uK	h	da	u

0
1
2
3
4
5
6
7
8
9

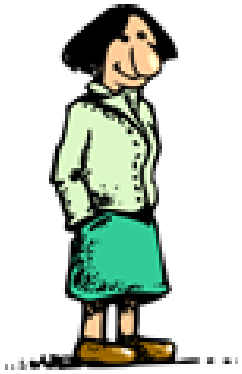

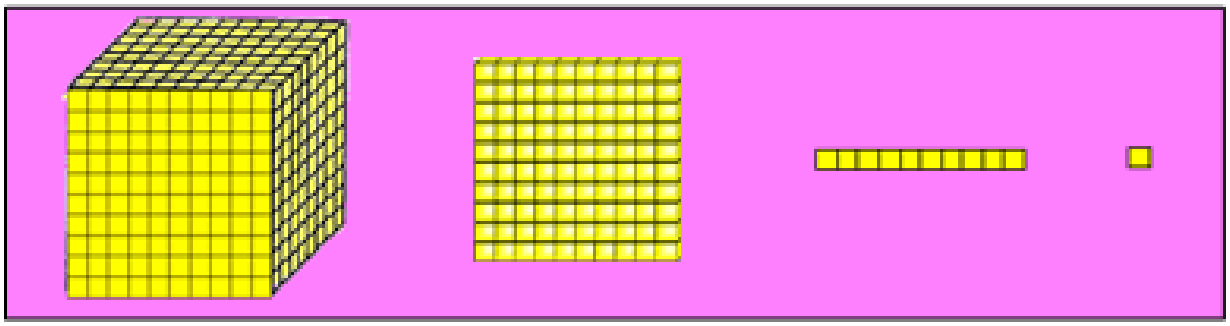

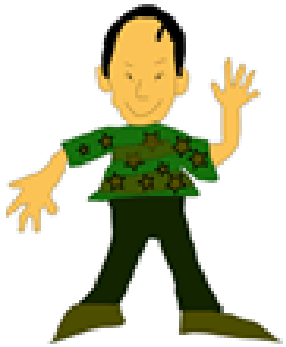

SCOMPONI IL NUMERO: u ☐ da ☐ h ☐ uK ☐

COMPONI IL NUMERO: 330

uK	h	da	u

0
1
2
3
4
5
6
7
8
9

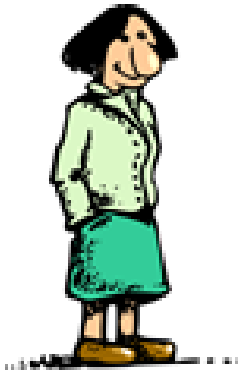

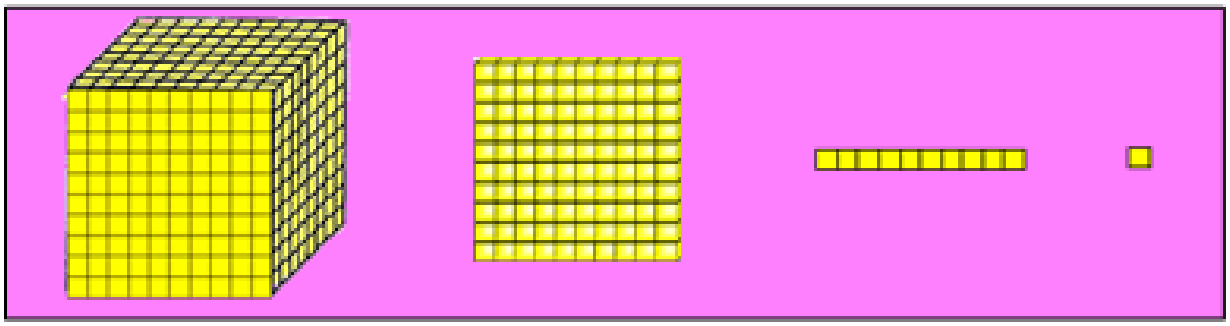

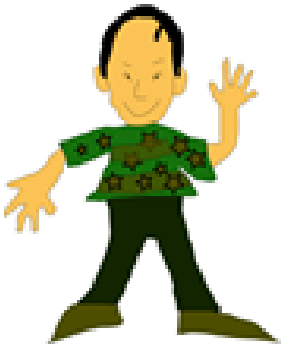

SCOMPONI IL NUMERO: u ☐ da ☐ h ☐ uK ☐

COMPONI IL NUMERO: 33

uK	h	da	u

0
1
2
3
4
5
6
7
8
9

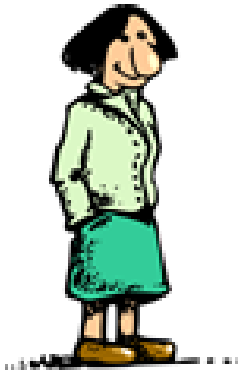

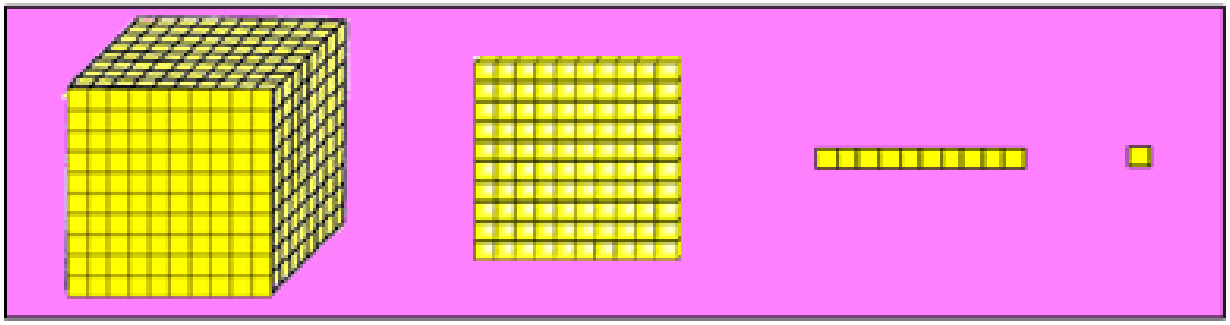

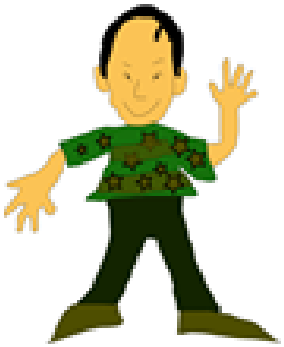

SCOMPONI IL NUMERO: u ☐ da ☐ h ☐ uK ☐

COMPONI IL NUMERO: 3

uK	h	da	u

0
1
2
3
4
5
6
7
8
9

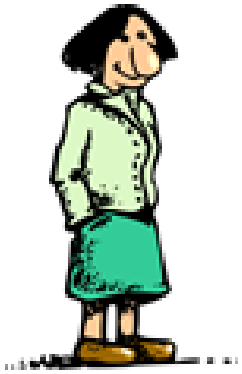

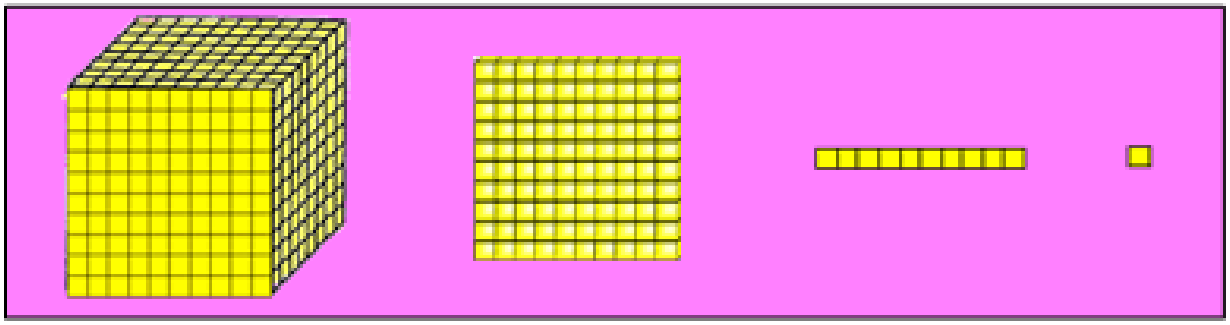

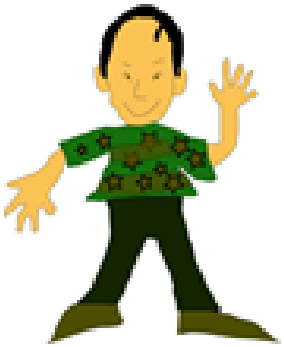

SCOMPONI IL NUMERO: u ☐ da ☐ h ☐ uK ☐

COMPONI IL NUMERO: 400

uK	h	da	u

0
1
2
3
4
5
6
7
8
9

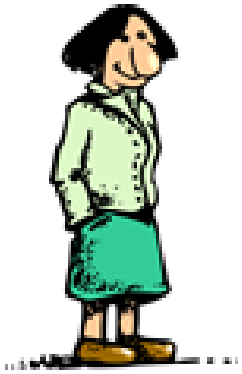

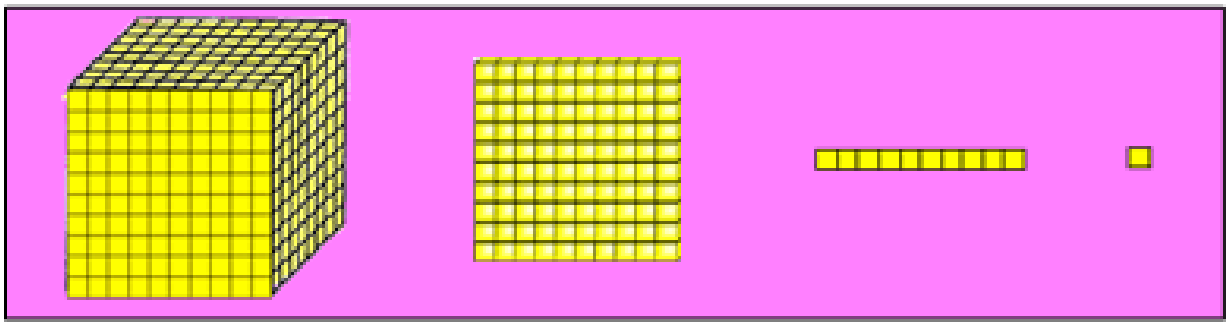

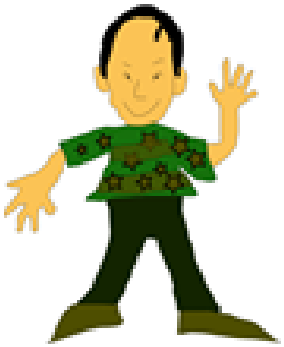

SCOMPONI IL NUMERO: u ☐ da ☐ h ☐ uK ☐

COMPONI IL NUMERO: 40

uK	h	da	u

0
1
2
3
4
5
6
7
8
9

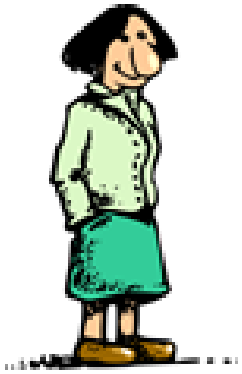

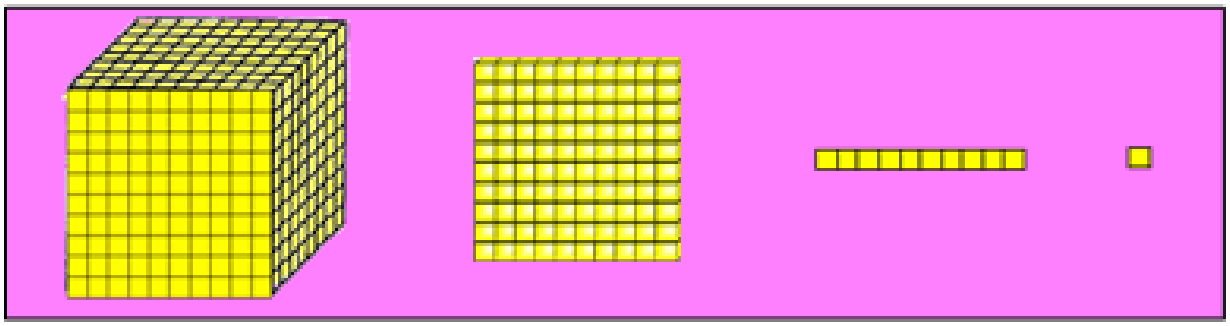

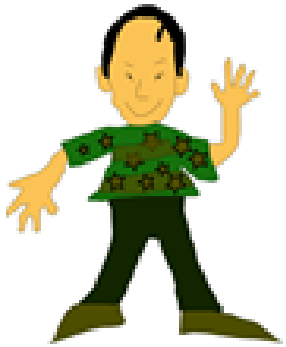

SCOMPONI IL NUMERO: u ☐ da ☐ h ☐ uK ☐

COMPONI IL NUMERO: 4

uK	h	da	u

0
1
2
3
4
5
6
7
8
9

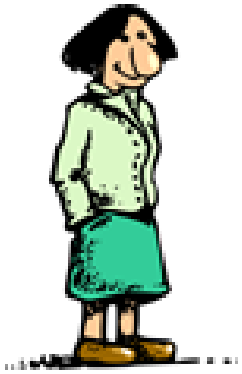

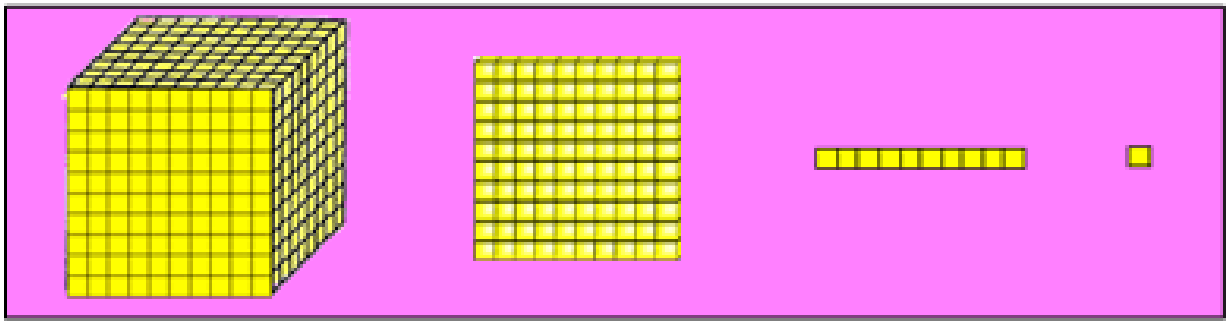

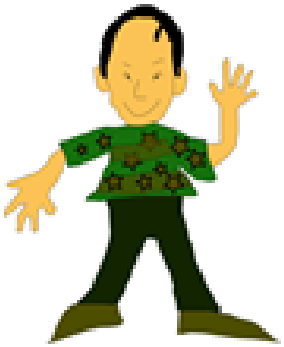

SCOMPONI IL NUMERO: u ☐ da ☐ h ☐ uK ☐

COMPONI IL NUMERO: 1 000

uK	h	da	u

0
1
2
3
4
5
6
7
8
9

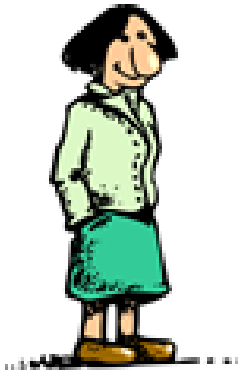

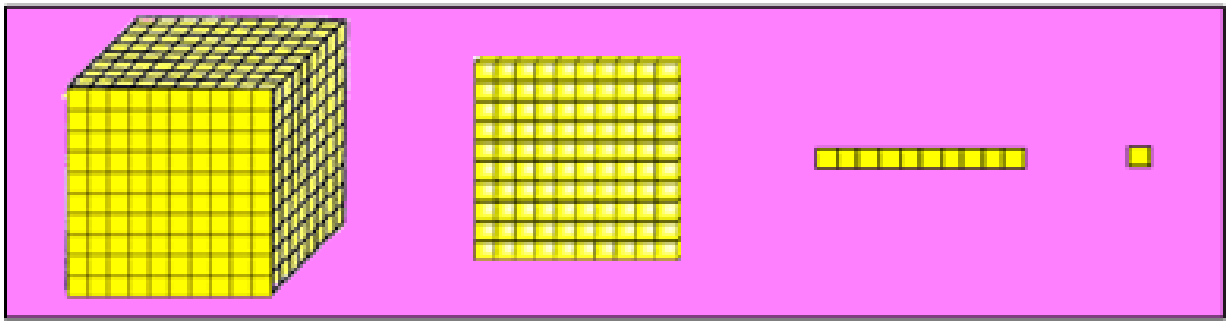

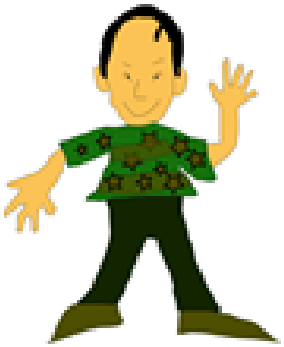

SCOMPONI IL NUMERO: u ☐ da ☐ h ☐ uK ☐

COMPONI IL NUMERO: 100

uK	h	da	u

0
1
2
3
4
5
6
7
8
9

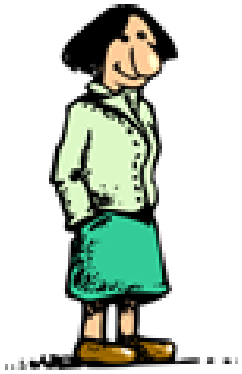

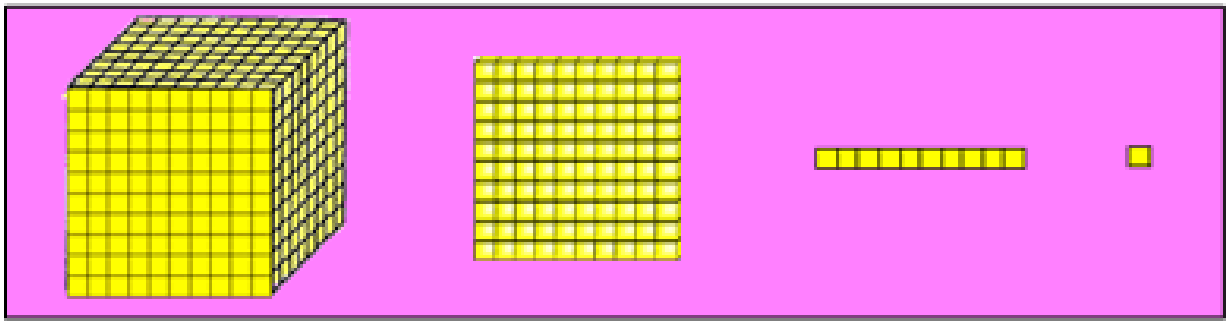

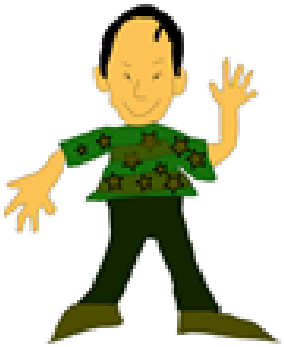

SCOMPONI IL NUMERO: u ☐ da ☐ h ☐ uK ☐

COMPONI IL NUMERO: 10

uK	h	da	u

0
1
2
3
4
5
6
7
8
9

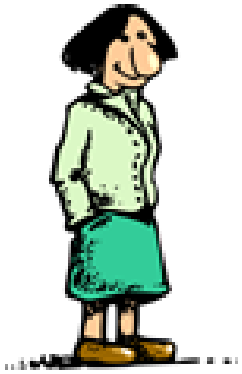

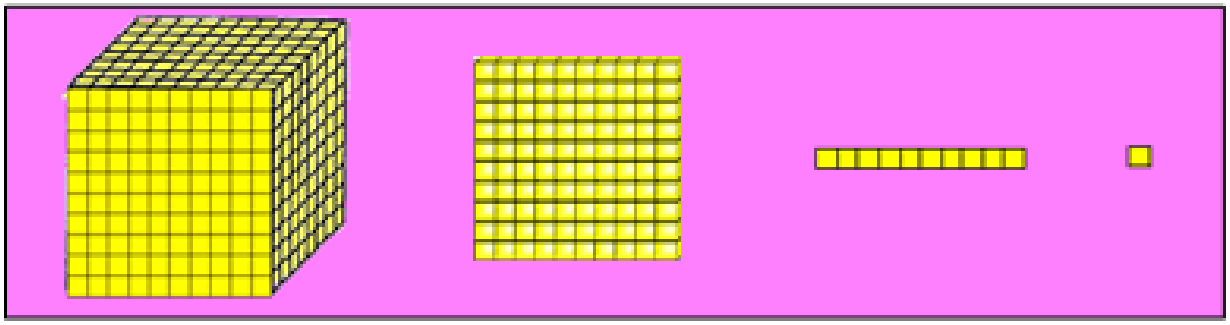

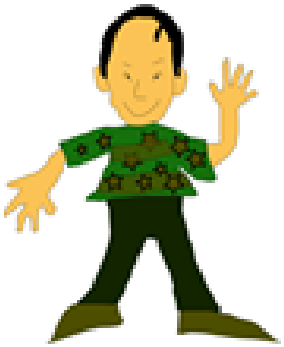

SCOMPONI IL NUMERO: u ☐ da ☐ h ☐ uK ☐

COMPONI IL NUMERO: 1 001

uK	h	da	u

0
1
2
3
4
5
6
7
8
9

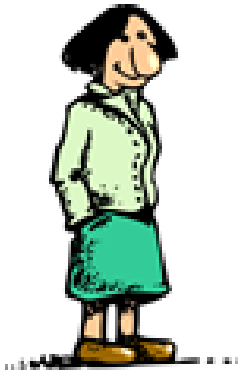

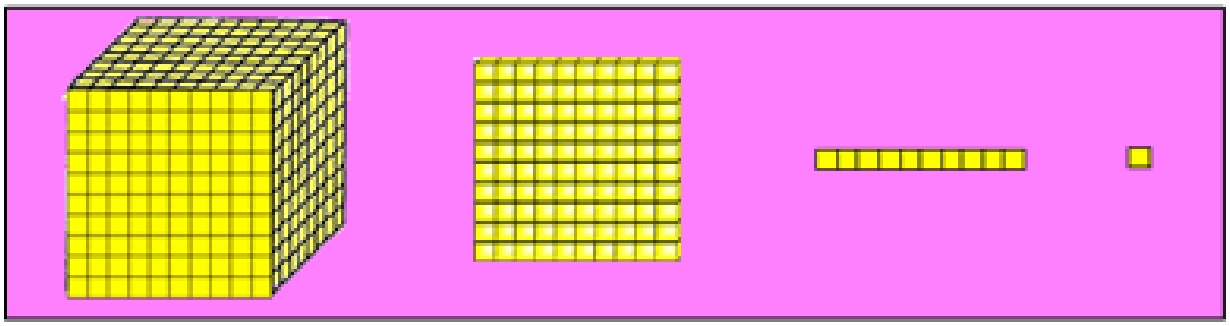

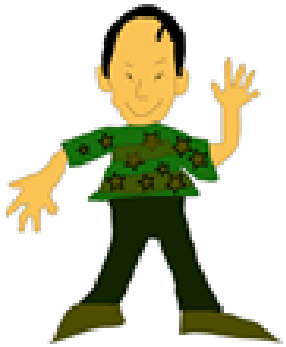

SCOMPONI IL NUMERO: u ☐ da ☐ h ☐ uK ☐

COMPONI IL NUMERO: 1 100

uK	h	da	u

0
1
2
3
4
5
6
7
8
9

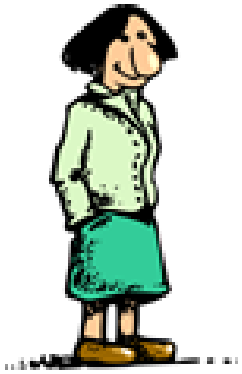

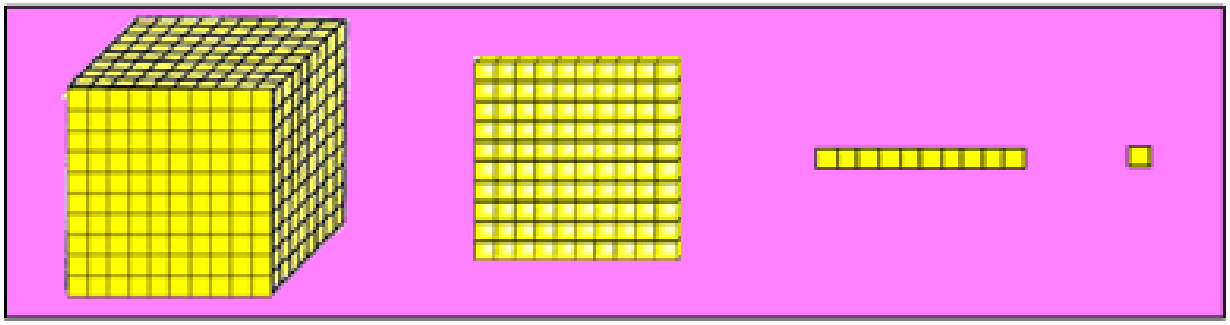

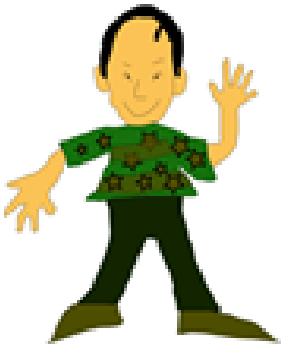

SCOMPONI IL NUMERO: u ☐ da ☐ h ☐ uK ☐

COMPONI IL NUMERO: 1 010

uK	h	da	u

0
1
2
3
4
5
6
7
8
9

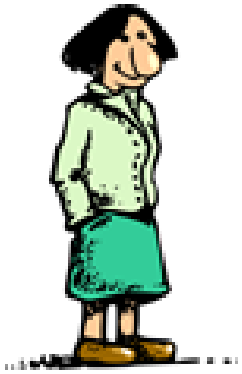

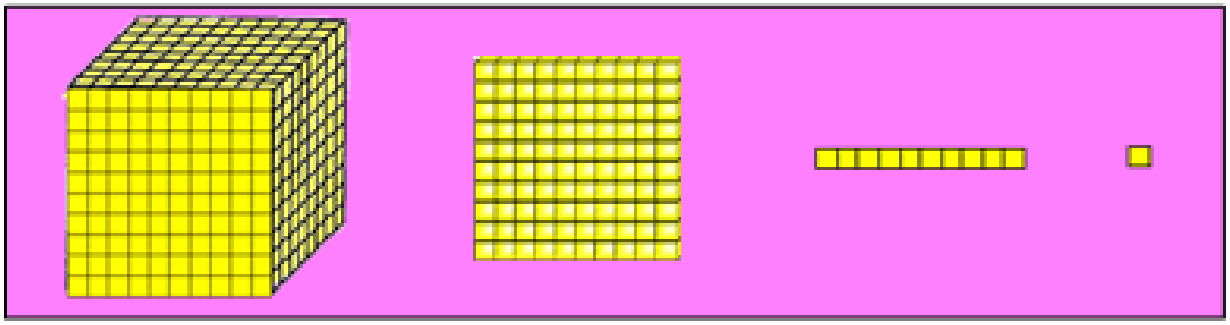

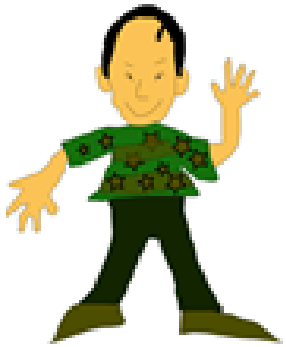

SCOMPONI IL NUMERO: u ☐ da ☐ h ☐ uK ☐

COMPONI IL NUMERO: 1 111

uK	h	da	u

0
1
2
3
4
5
6
7
8
9

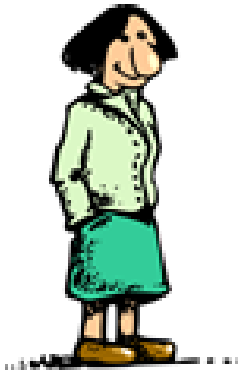

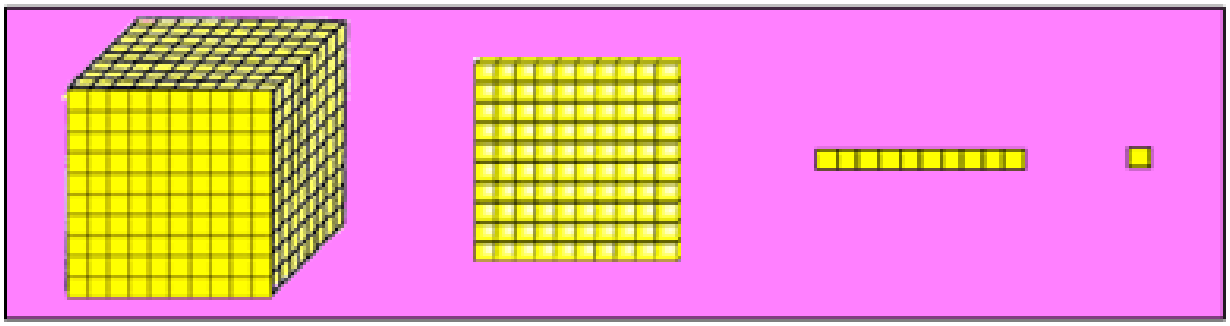

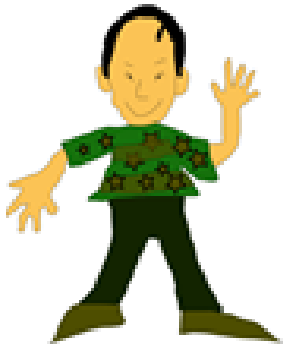

SCOMPONI IL NUMERO: u ☐ da ☐ h ☐ uK ☐

COMPONI IL NUMERO: 1 234

uK	h	da	u

0
1
2
3
4
5
6
7
8
9

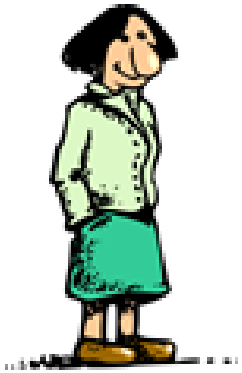

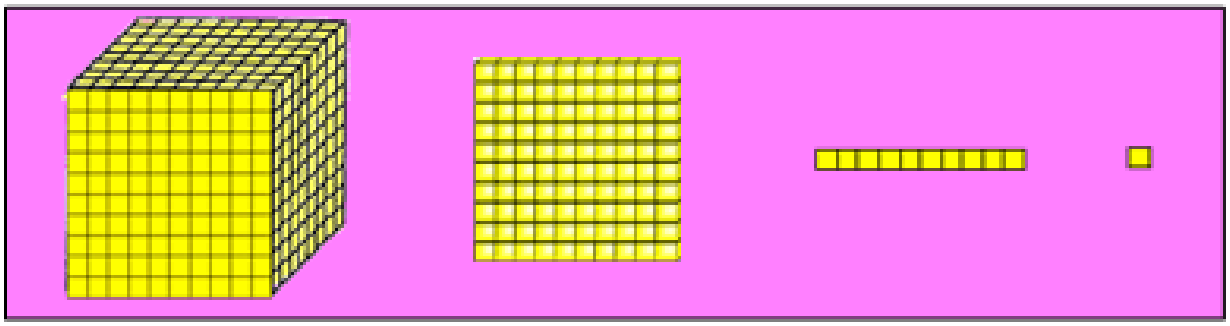

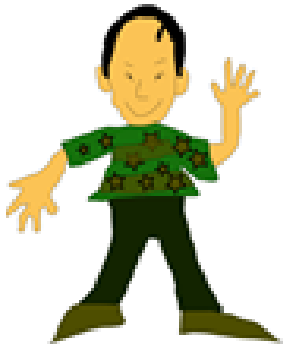

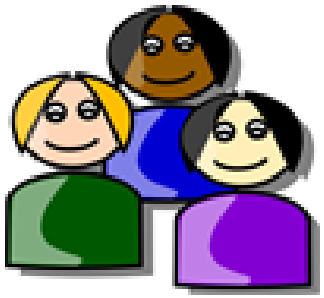

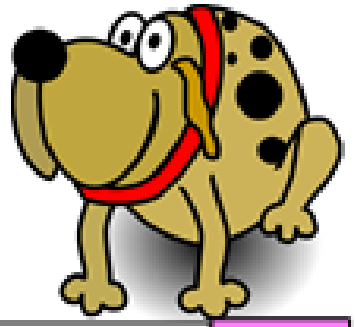

SCOMPONI IL NUMERO: u ☐ da ☐ h ☐ uK ☐

uK	h	da	u
	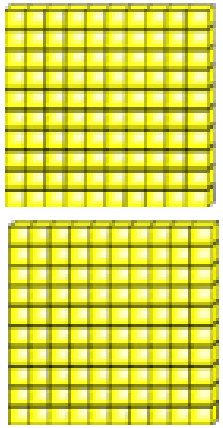	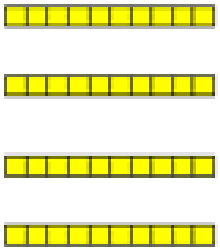	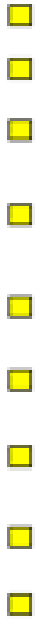

0 1 2 3 4 5 6 7 8 9

SCOMPONI IL NUMERO: u ☐ da ☐ h ☐ uK ☐

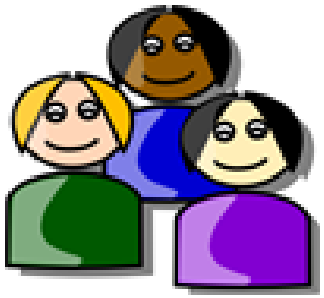

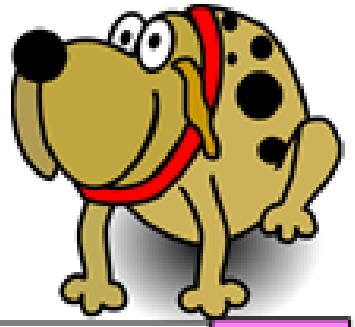

CHE NUMERO E'?: ☐☐☐☐

uK	h	da	u
	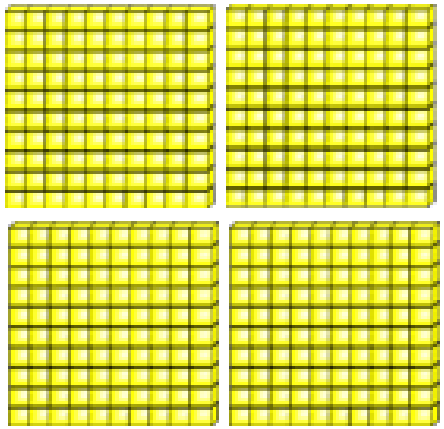	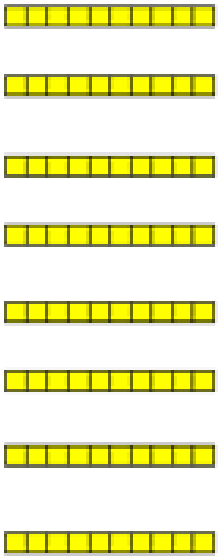	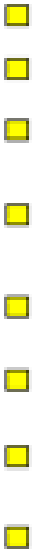

0 1 2 3 4 5 6 7 8 9

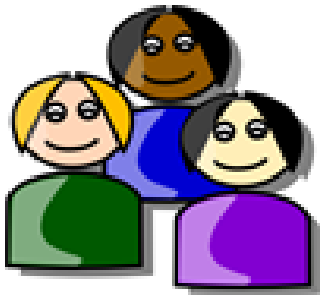

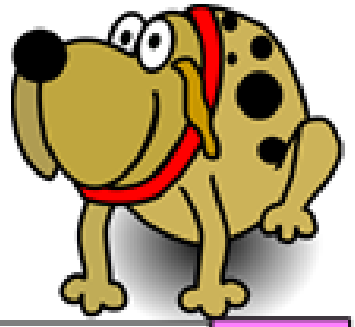

SCOMPONI IL NUMERO: u ☐ da ☐ h ☐ uK ☐

CHE NUMERO E'?: ☐☐☐☐

uK	h	da	u
	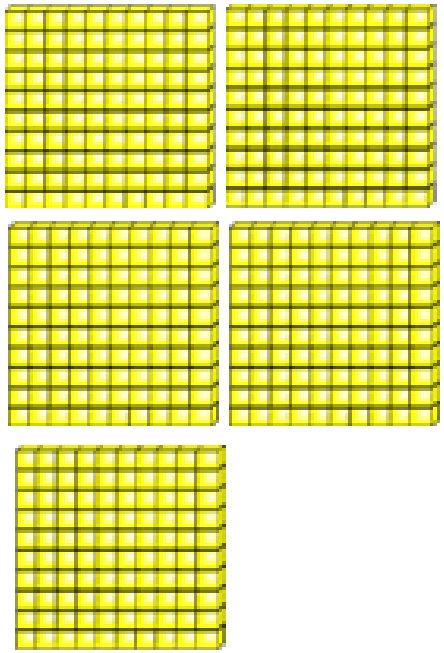		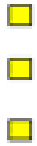

0
1
2
3
4
5
6
7
8
9

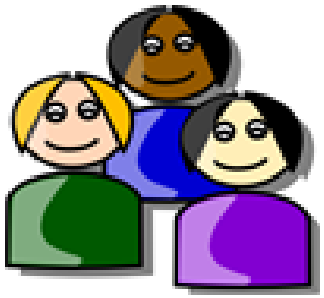

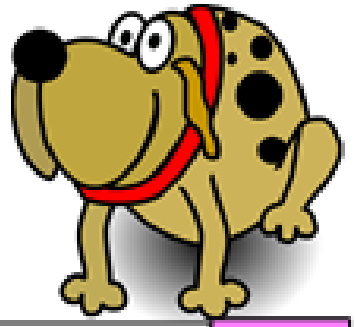

SCOMPONI IL NUMERO: u ☐ da ☐ h ☐ uK ☐

CHE NUMERO E'?: ☐☐☐☐

uK	h	da	u

0 1 2 3 4 5 6 7 8 9

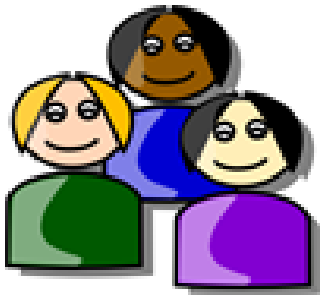

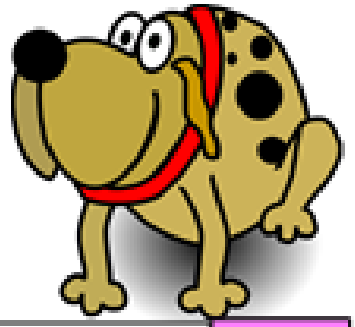

SCOMPONI IL NUMERO: u ☐ da ☐ h ☐ uK ☐

CHE NUMERO E'?: ☐☐☐☐

uK	h	da	u
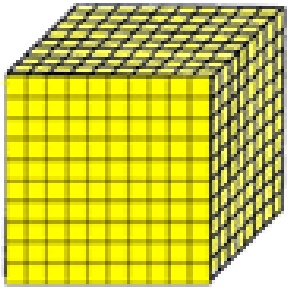			⋮

0
1
2
3
4
5
6
7
8
9

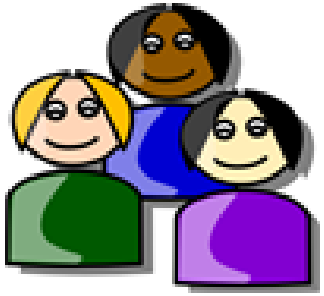

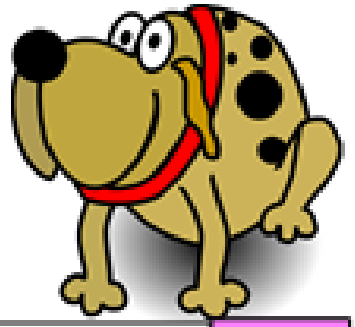

SCOMPONI IL NUMERO: u ☐ da ☐ h ☐ uK ☐

CHE NUMERO E'?: ☐☐☐☐

uK	h	da	u
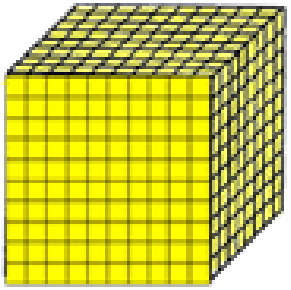		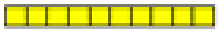	

0
1
2
3
4
5
6
7
8
9

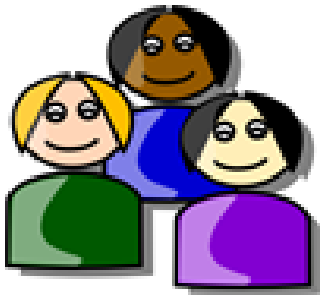

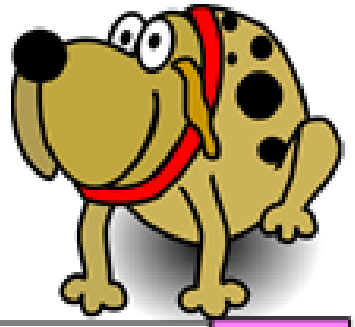

SCOMPONI IL NUMERO: u ☐ da ☐ h ☐ uK ☐

CHE NUMERO E'?: ☐☐☐☐

uK	h	da	u
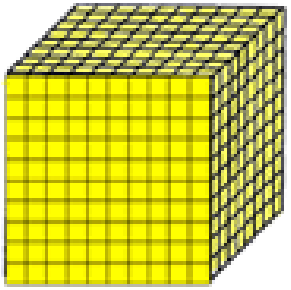	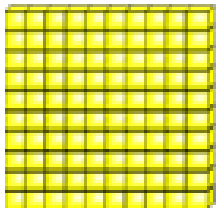	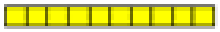	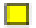

0
1
2
3
4
5
6
7
8
9

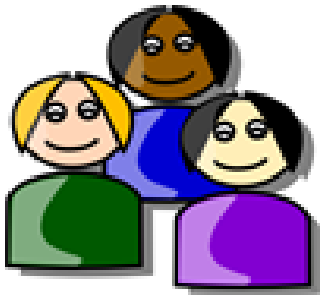

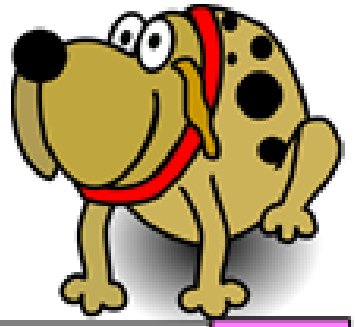

SCOMPONI IL NUMERO: u ☐ da ☐ h ☐ uK ☐

CHE NUMERO E'?: ☐☐☐☐

uK	h	da	u
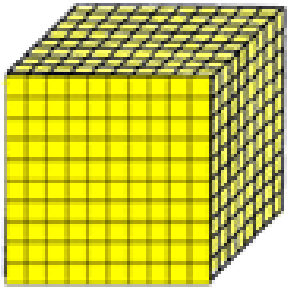	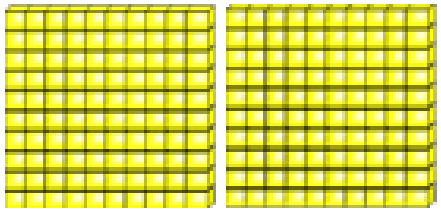	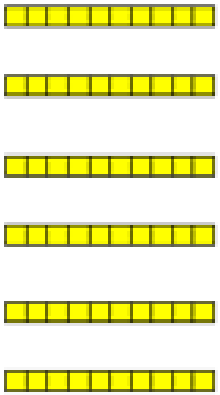	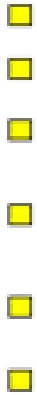

0 1 2 3 4 5 6 7 8 9

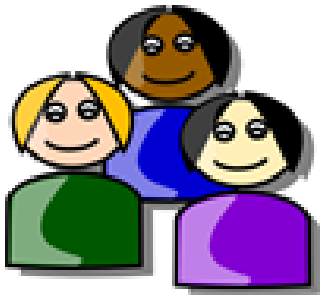

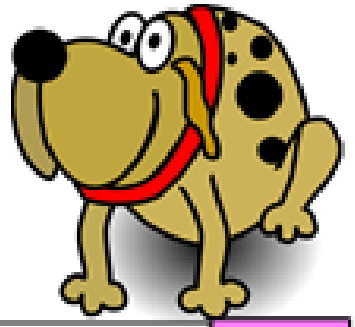

SCOMPONI IL NUMERO: u ☐ da ☐ h ☐ uK ☐

CHE NUMERO E'?: ☐☐☐☐

uK	h	da	u
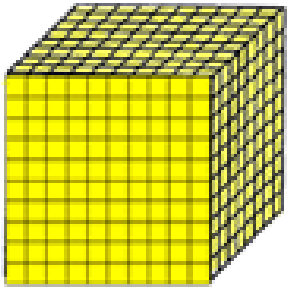	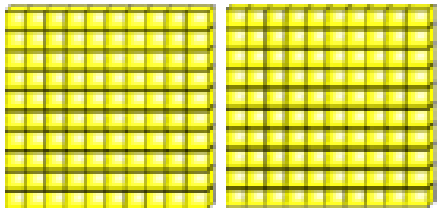	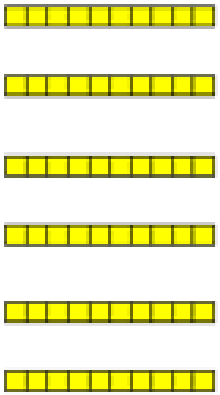	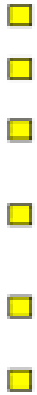

0 1 2 3 4 5 6 7 8 9

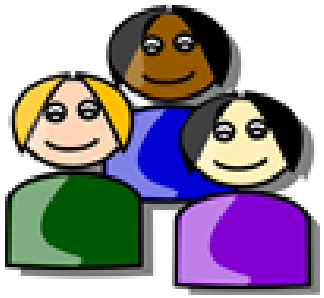

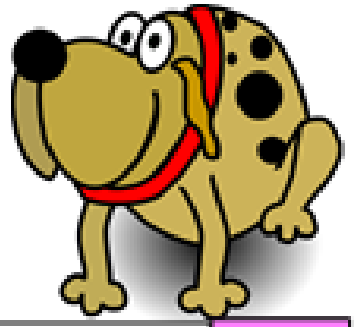

SCOMPONI IL NUMERO: u ☐ da ☐ h ☐ uK ☐

CHE NUMERO E'?: ☐☐☐☐

uK	h	da	u
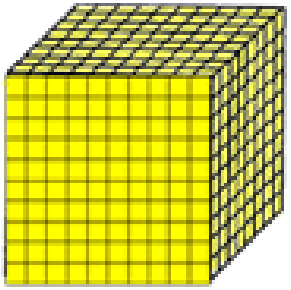	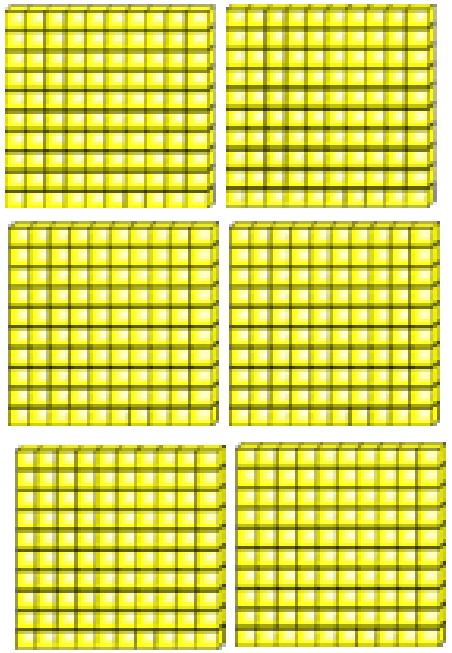	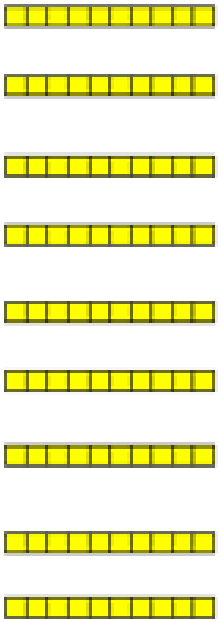	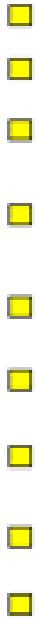

0
1
2
3
4
5
6
7
8
9

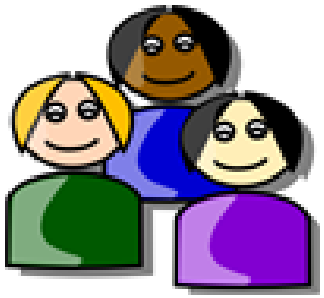

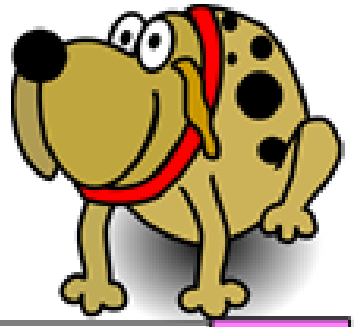

SCOMPONI IL NUMERO: u ☐ da ☐ h ☐ uK ☐

CHE NUMERO E'?: ☐☐☐☐

uK	h	da	u
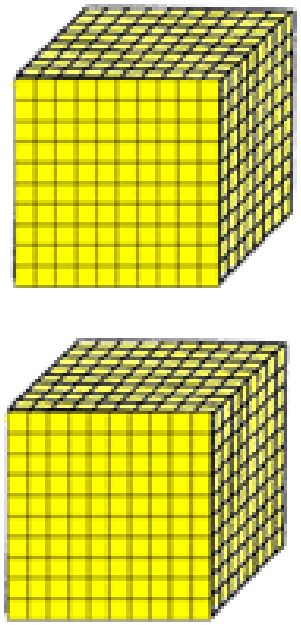	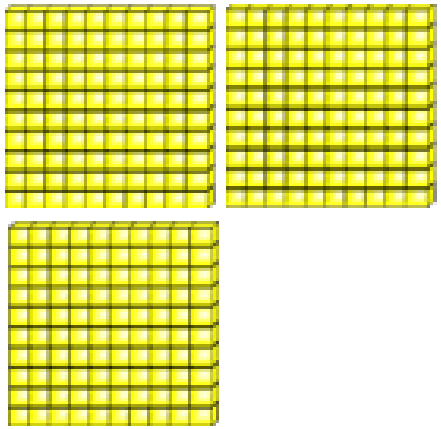	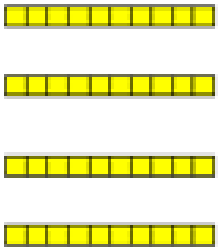	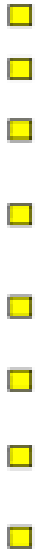

0	1	2	3	4	5	6	7	8	9

SCOMPONI IL NUMERO: u ☐ da ☐ h ☐ uK ☐

CHE NUMERO E'?: ☐☐☐☐